Homework Log

Week of: April 27 - May 1

Day	Homework	Reminders
Monday	**Shape Ten-Frame**	
Tuesday	**Domino Bonds**	
Wednesday	**Adding Butterflies**	
Thursday	**Busy Bee #26**	
Friday		

Count the corners. Fill in the 10 frame: Write the number (see sample)

Name:_____ **Starfall**®

Shape Ten-Frames

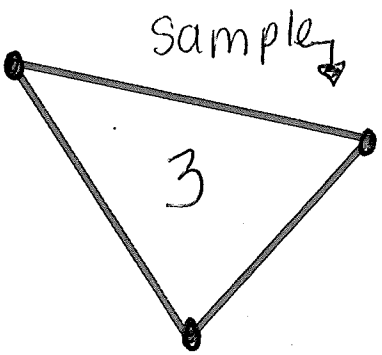

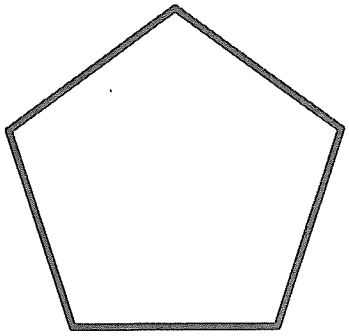

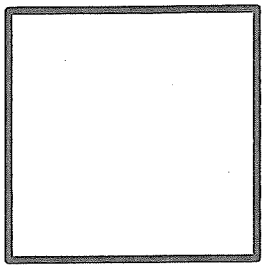

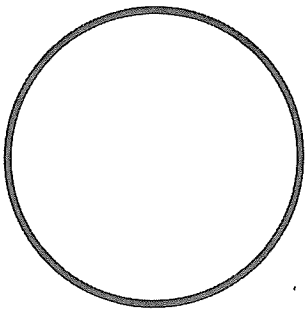

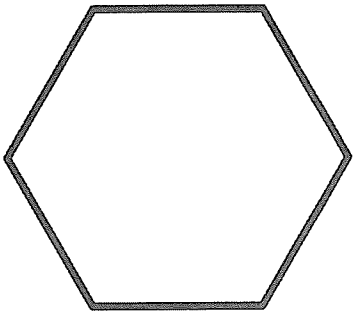

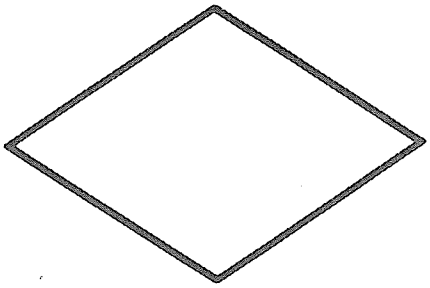

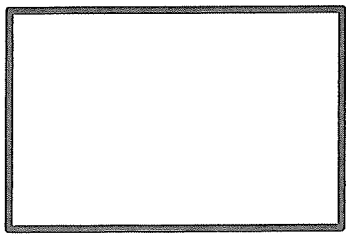

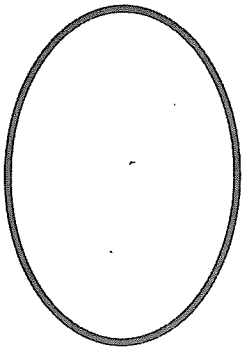

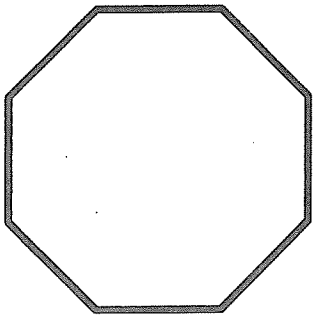

Name_____ Date_____

Domino Bonds.

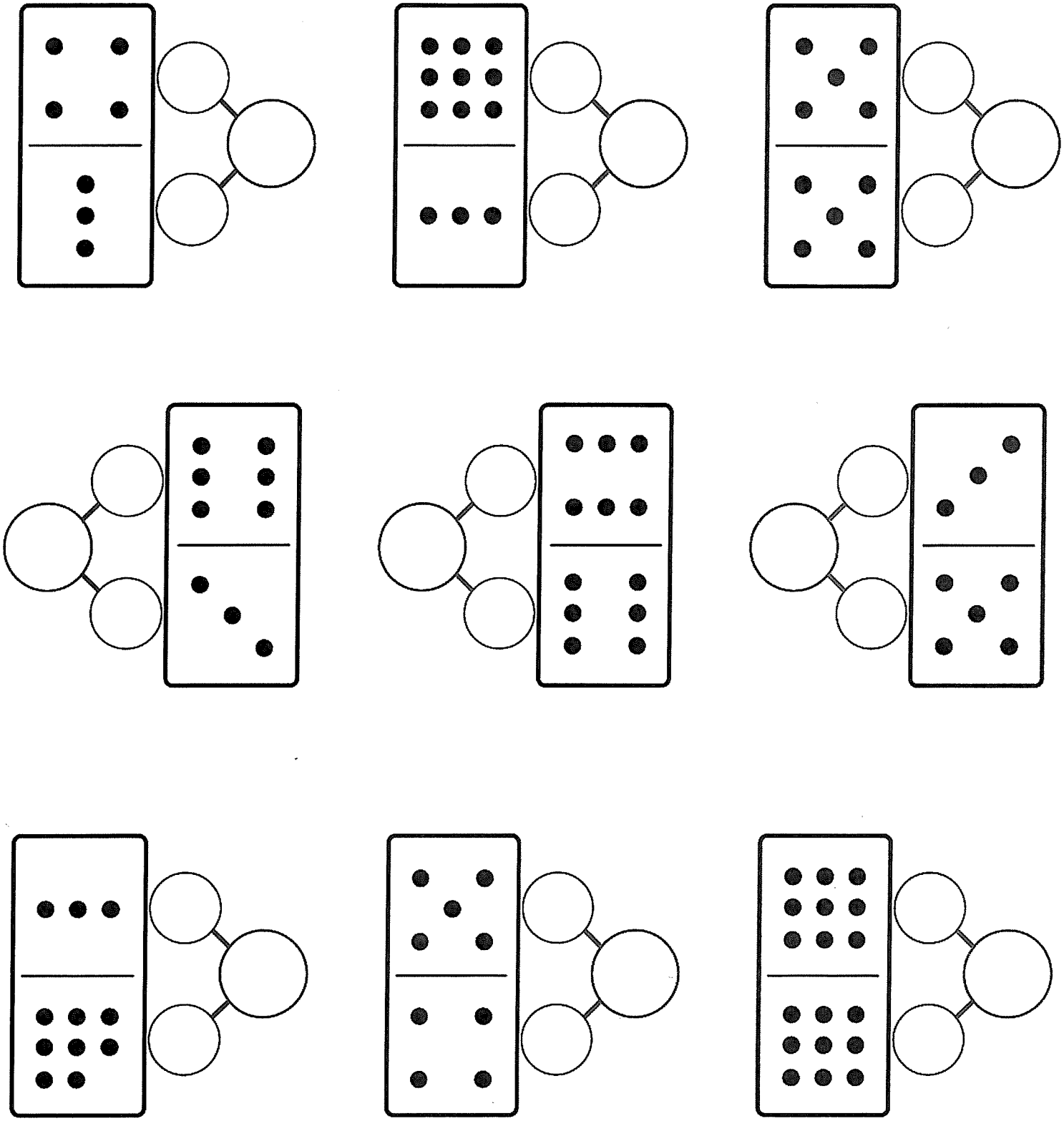

Count the dots on each domino. Write it and add them.

Name: _____

Adding Butterflies

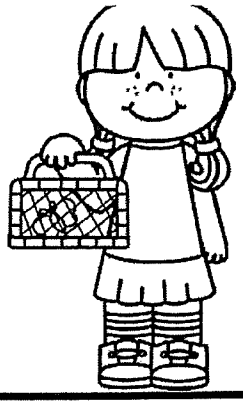

Add the spots on the wings of the butterfly together.
Write the addition sentence.

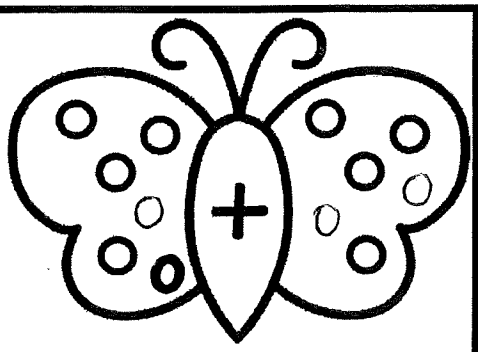

___ + ___ = ___

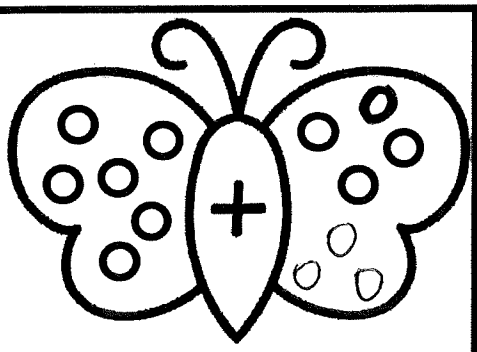

___ + ___ = ___

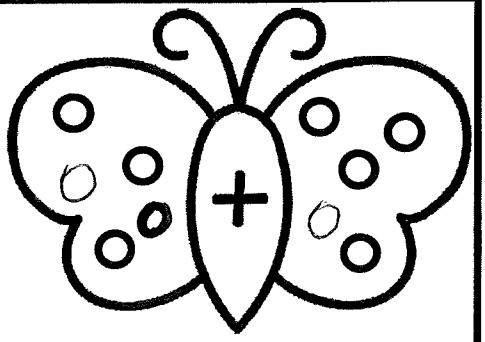

___ + ___ = ___

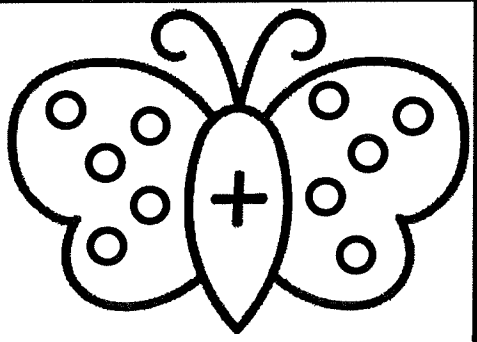

___ + ___ = ___

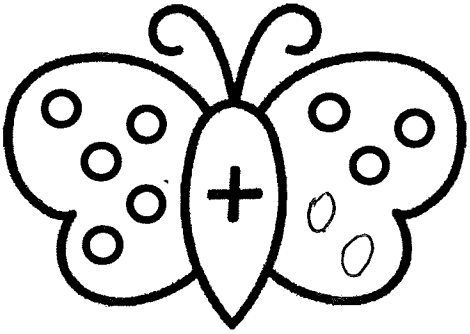

___ + ___ = ___

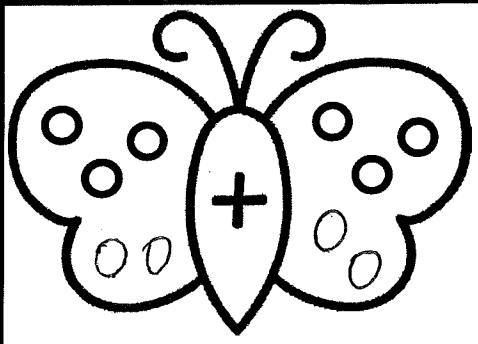

___ + ___ = ___

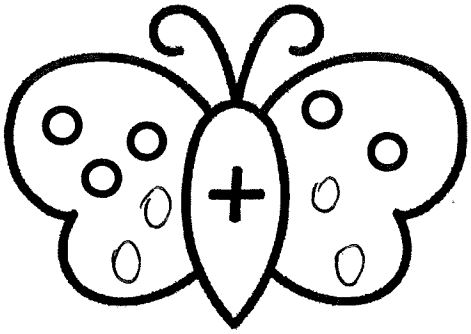

___ + ___ = ___

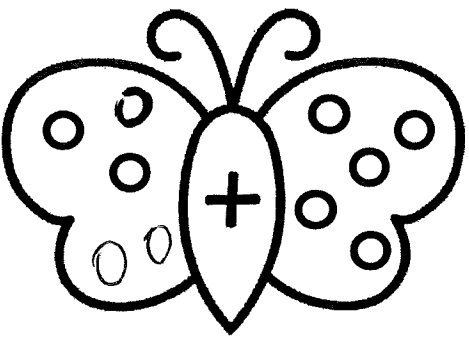

___ + ___ = ___

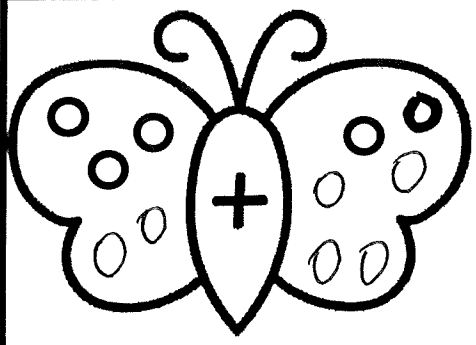

___ + ___ = ___

©Tenny-Lynn Creations

count How many Number 26 you colored and write the number here :

Name _____

Busy Bee Find me!

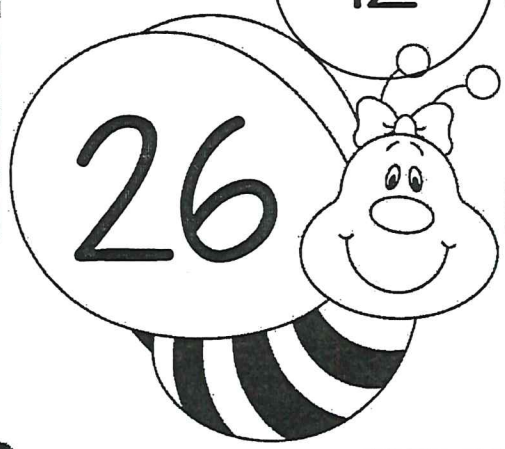

Find the number in the bee's wings. Color each one.

26	16	26	21	26	27	26
21	26	12	17	26	24	18
12	26	21	16	26	27	
13	26	21	12	26		

Check your work! Did you find all 10?