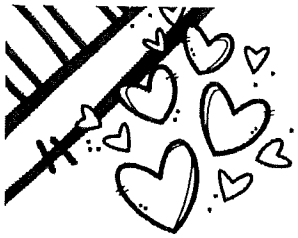

Homework Log

Week of: Feb. 2nd. - Feb. 6th.

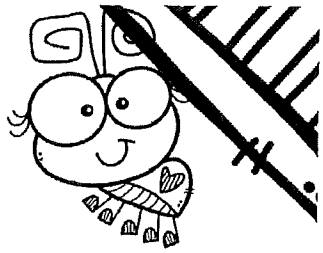

Day	Homework	Reminders
Monday 2/2	**Valentines Shapes**	**Already Taught:** Numbers: 1-16 Before / after Greater / less than / equal (< > =)
Tuesday 2/3	**Valentine 10 frames**	Colors: All 2D shapes: All 3D shapes: cube, pyramid, cone Patterns: AB, ABB, ABC
Wednesday 2/4	**Let's practice the number 17**	
Thursday 2/5	**Greater than (>)** **OR** **Less than (<)**	
Friday 2/6		

SCHOLASTIC

My BIG World with CLIFFORD

recognizing shapes

My name _____

Valentine Shapes

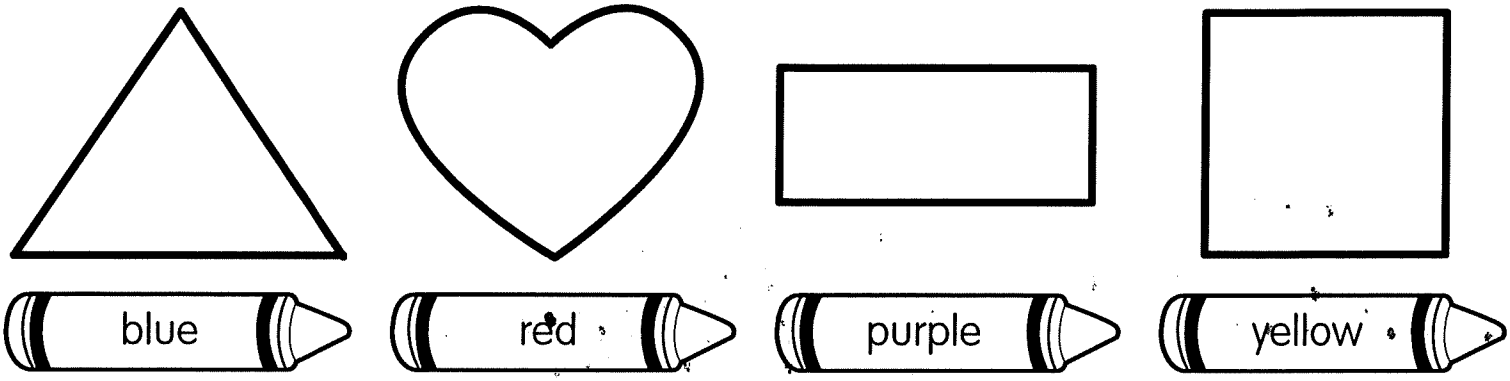

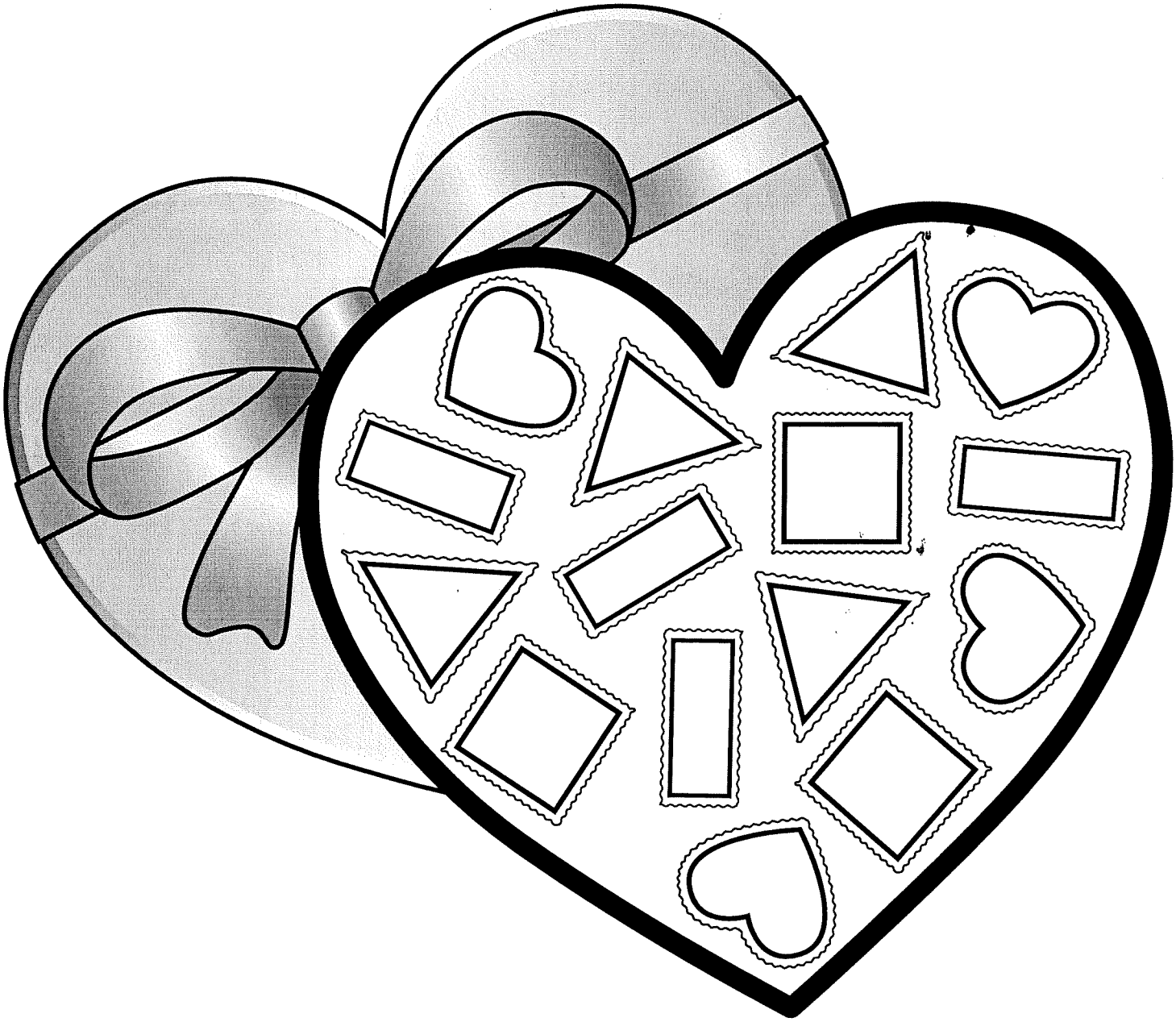

Use the key to color the valentine candies below.

©2021 Scholastic Inc. Permission granted to reproduce this page for classroom use only.

Valentine Ten Frames

Name _____

Fill in the ten frames to match the numbers on the hearts.

3

6

9

7

1

4

5

8

10

2

©The Kindergarten Connection for The Stem Laboratory

Name: _____

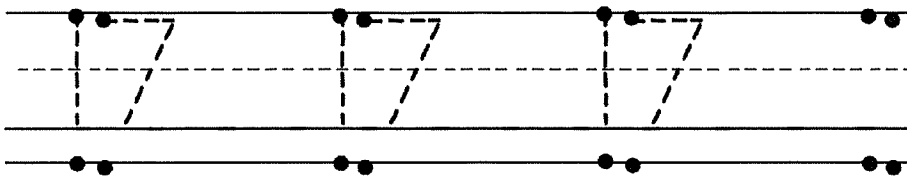

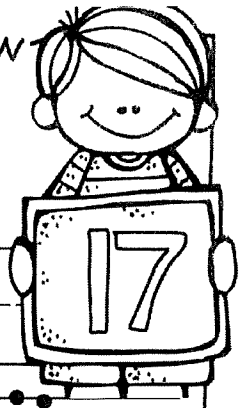

Let's practice the number 17!

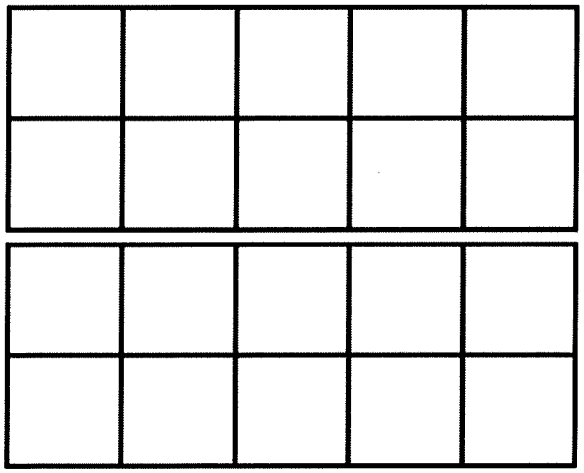

Make it:

Find it:

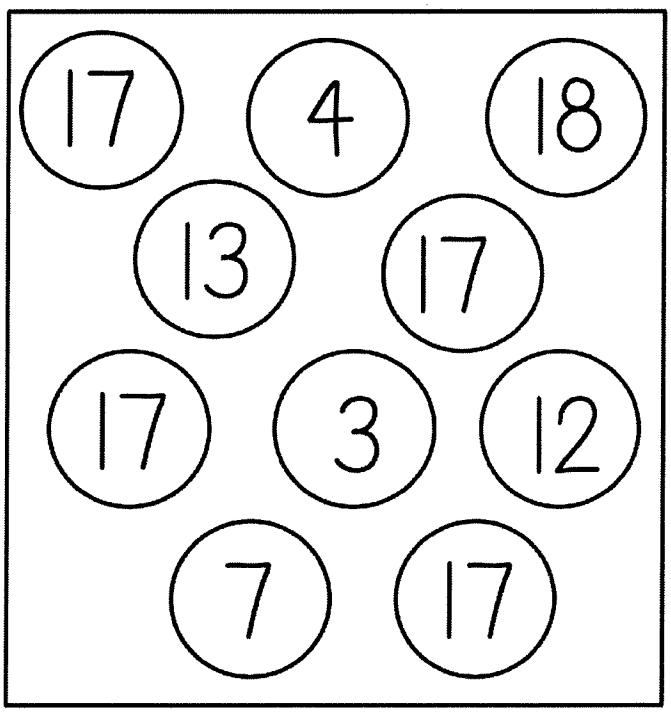

$$\begin{array}{r} 10 \\ +\ 7 \\ \hline 17 \end{array}$$

Solve it:

10 + ____ = 17

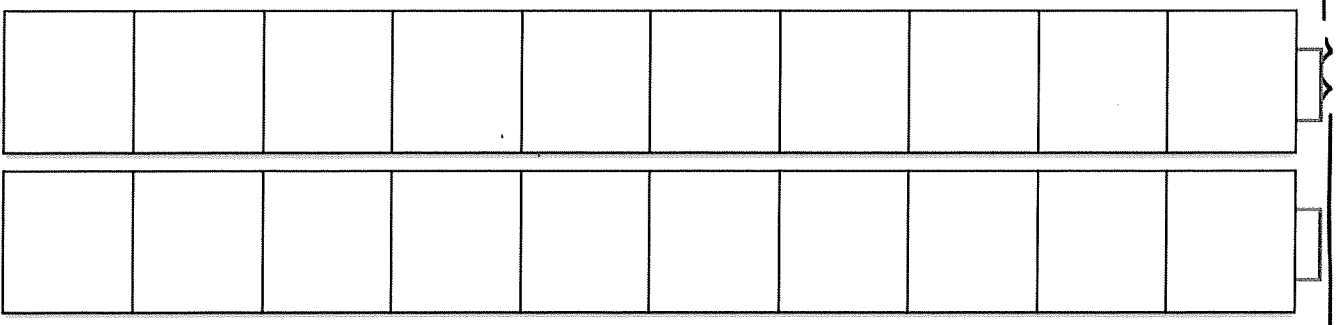

Build it:

©Miss Kindergarten

Name: _____

COMMON CORE | K.CC.7

Greater Than (>) or Less Than (<)

1

3 (>) 1

2

0 ( ) 4

3

6 ( ) 8

4

9 ( ) 3

5

5 ( ) 2

6

8 ( ) 7

Write a greater than or less than sign to solve the equation.