# Homework Log

Week of: February 10th - 14th

| Day | Homework | Reminders |
|---|---|---|
| Monday 2/10 | Pattern with Hearts | |
| Tuesday 2/11 | Valentine Ten Frame | |
| Wednesday 2/12 | Number 19 (practice, make it, find it, solve it, build it) | |
| Thursday 2/13 | Comparing Numbers | |
| Friday 2/14 | Happy Valentine's Day | Valentine's Day celebration (wear pink/red) |

SCHOLASTIC

My BIG World with CLIFFORD

My name _____

pattern recognition, shapes

# Patterns With Hearts

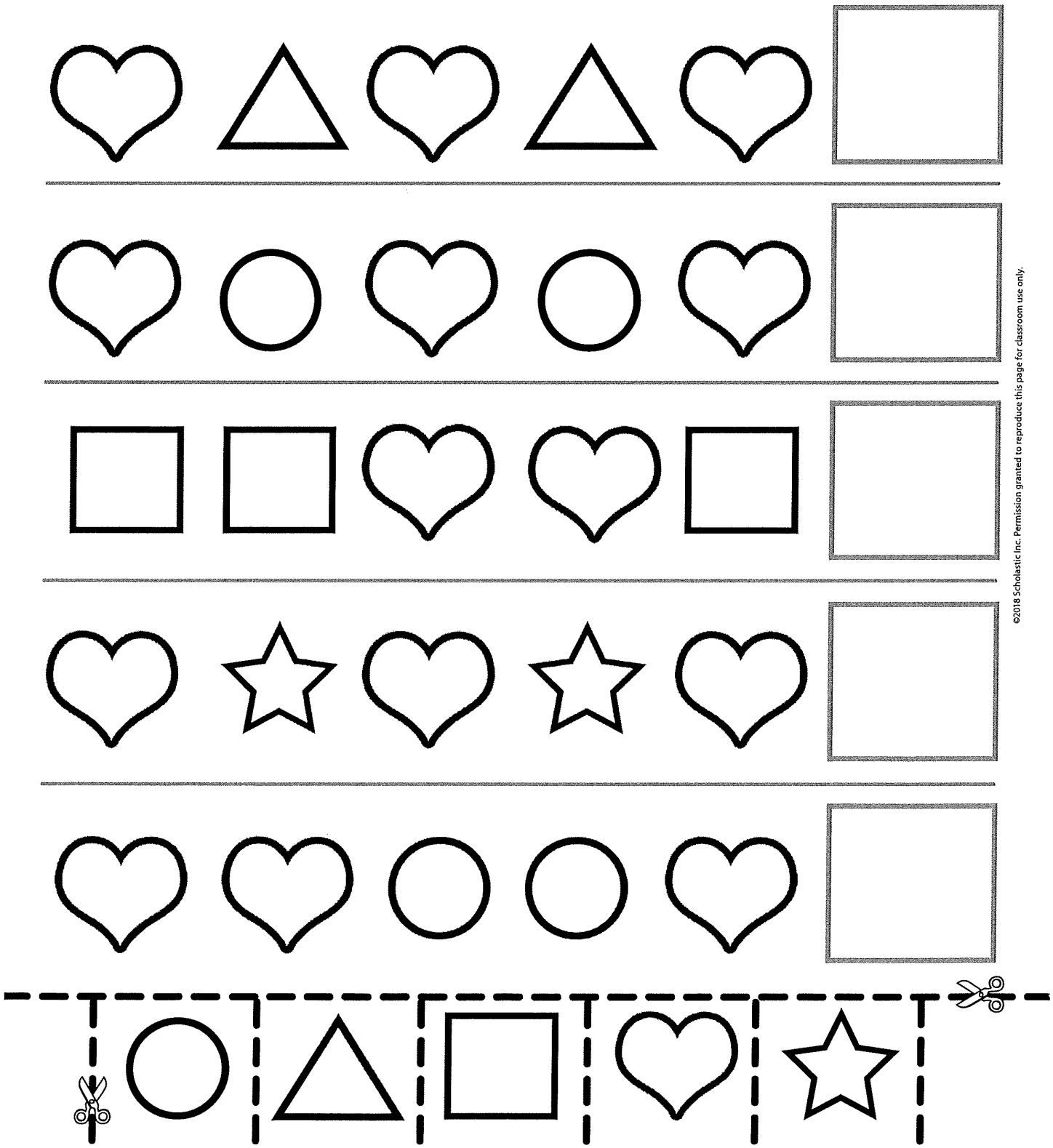

Cut out the shapes at the bottom of the page. Use them to finish the patterns.

©2018 Scholastic Inc. Permission granted to reproduce this page for classroom use only.

# Valentine Ten Frames

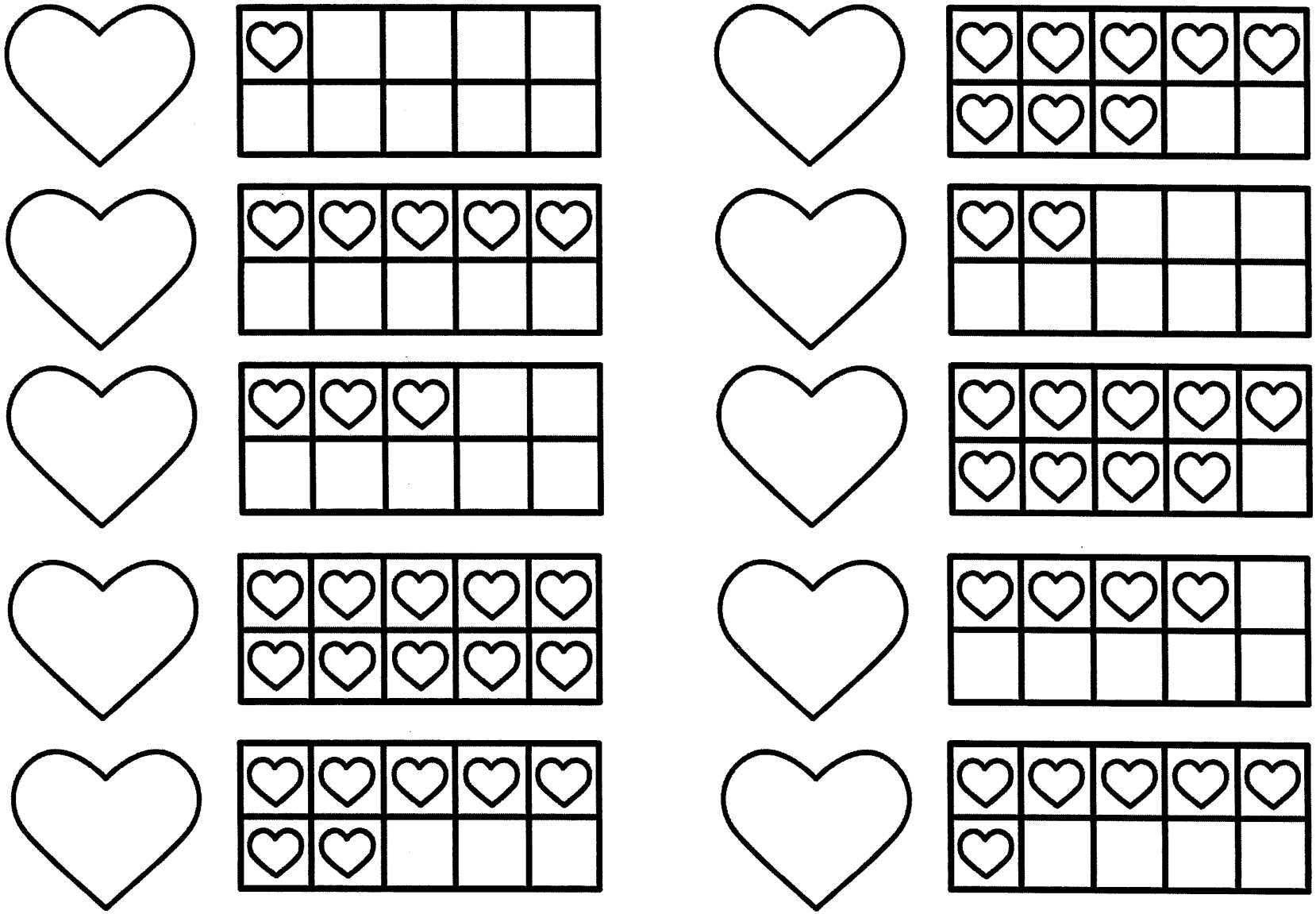

**Name** _____

Count the hearts in the ten frames and write the total.

©The Kindergarten Connection for The Stem Laboratory

Name: _____

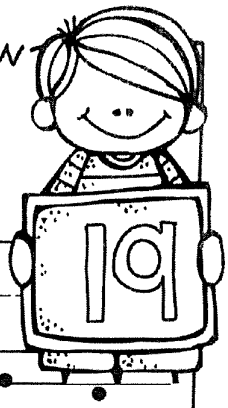

Let's practice the number 19!

Make it:

Find it:

11 19 18 13 19 19 3 12 9 19

Solve it:

10 + ____ = 19

Build it:

©Miss Kindergarten

Name:_____

# Comparing Numbers

Fill in the correct sign (<. >, or =) to compare each set of numbers.

0 ____ 3

5 ____ 2

4 ____ 2

3 ____ 1

5 ____ 5

4 ____ 3

1 ____ 4

0 ____ 0

2 ____ 2

1 ____ 5

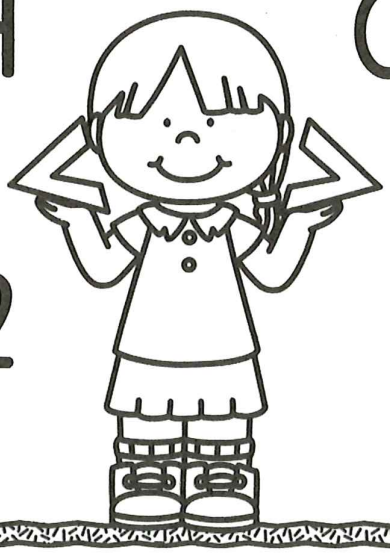