Name_____

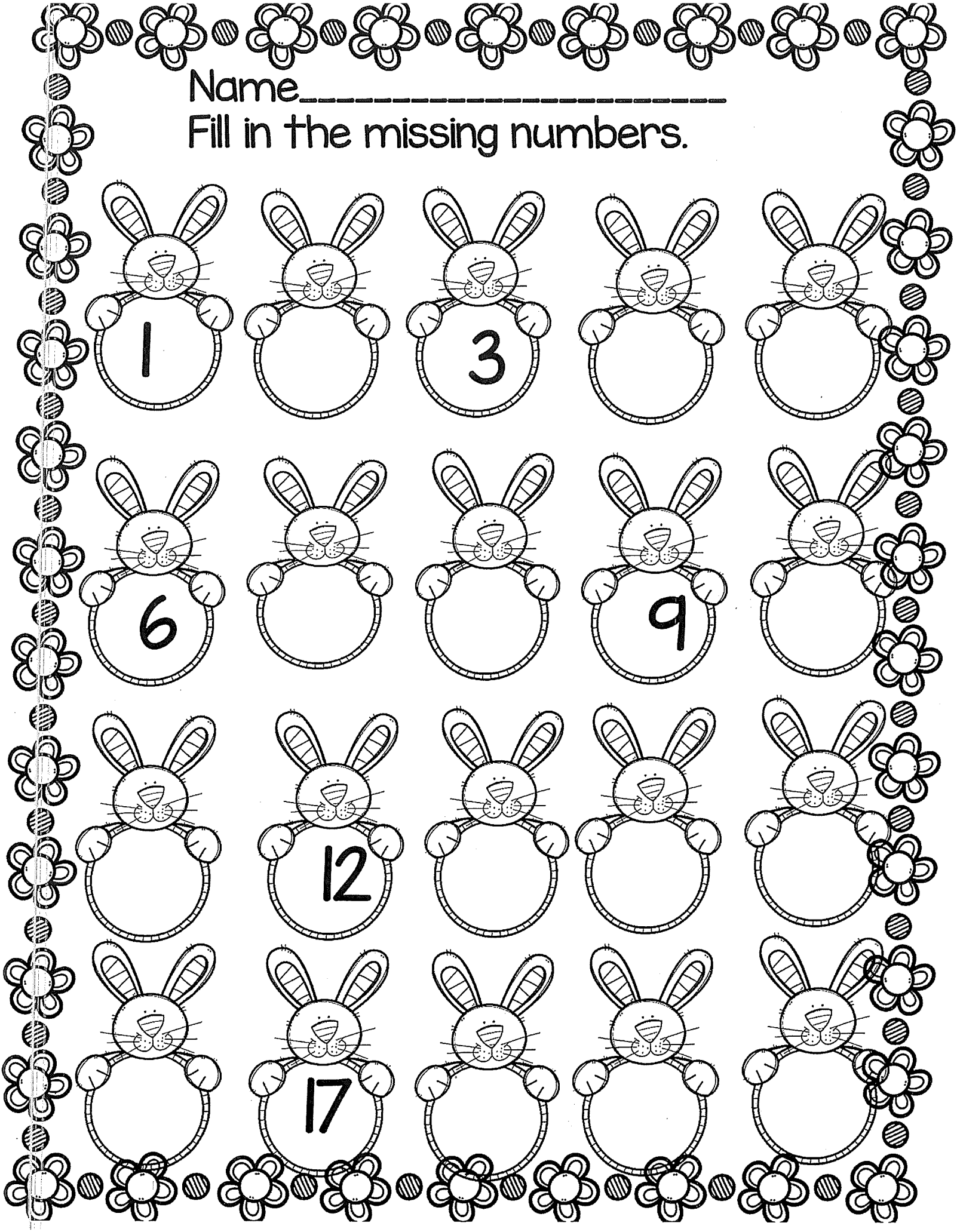

Fill in the missing numbers.

Name:_____ Starfall®

Addition Equations

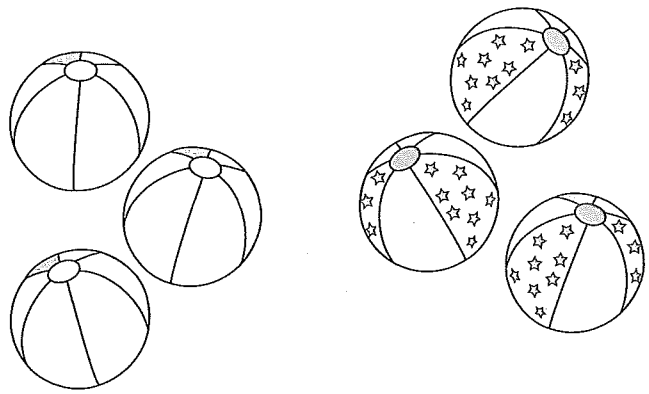

_____ + _____ = _____

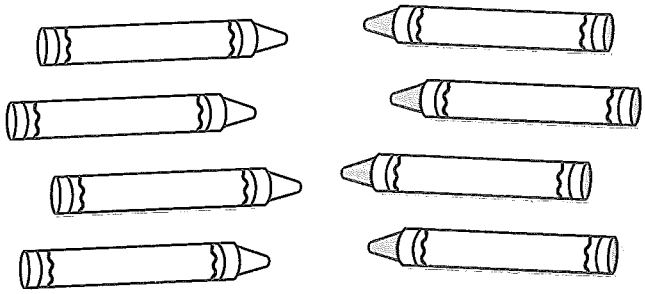

_____ + _____ = _____

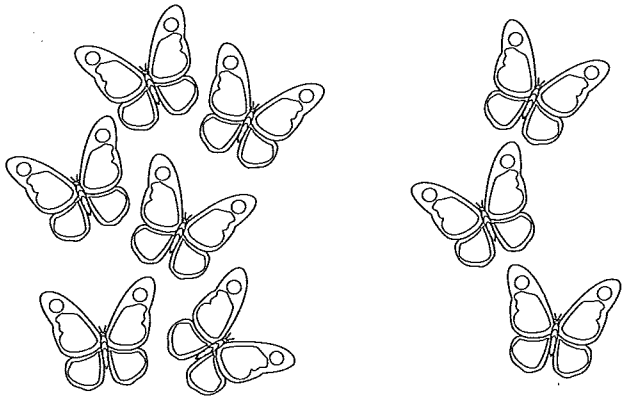

_____ + _____ = _____

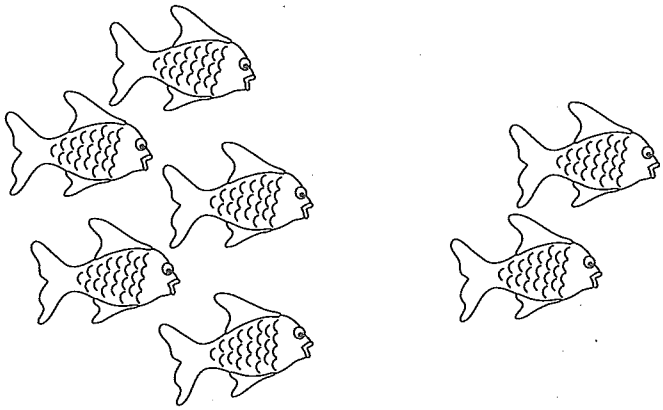

_____ + _____ = _____

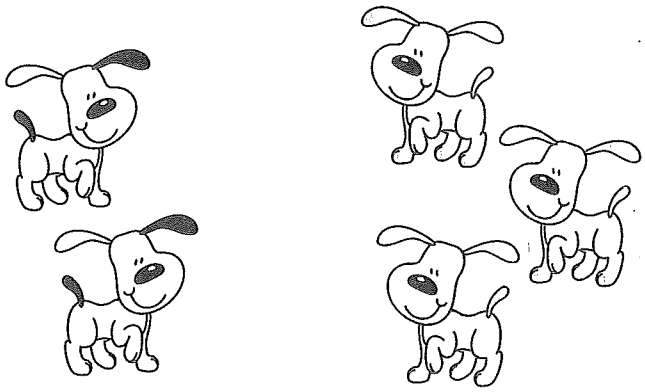

_____ + _____ = _____

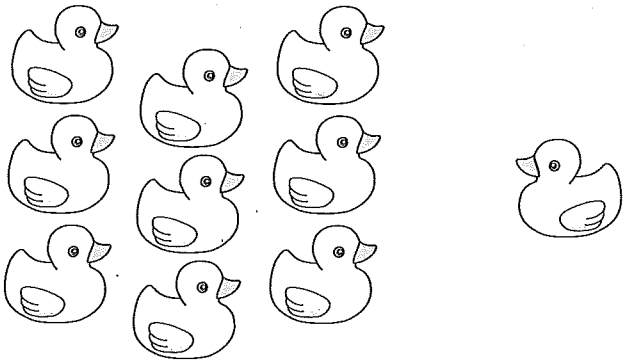

_____ + _____ = _____

name

Trace the Numbers

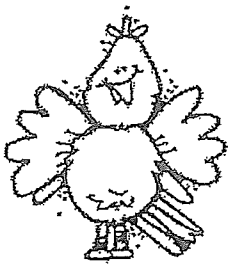

1	2	3	4	5
6	7	8	9	10
11	12	13	14	15
16	17	18	19	20
21	22	23	24	25
26	27	28	29	30

Name: _____

11	☐	2	2	☐	17
13	☐	8	8	☐	8
5	☐	15	13	☐	13
1	☐	20	17	☐	7

teacherspayteachers.com/Store/Catherine-S

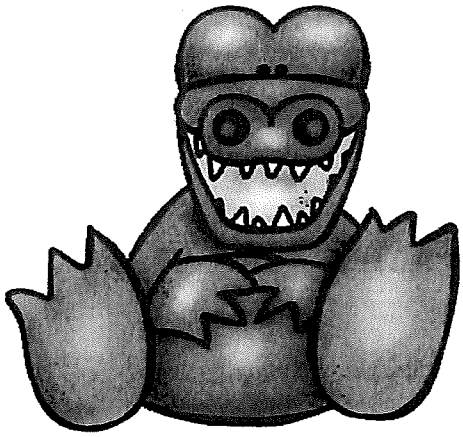

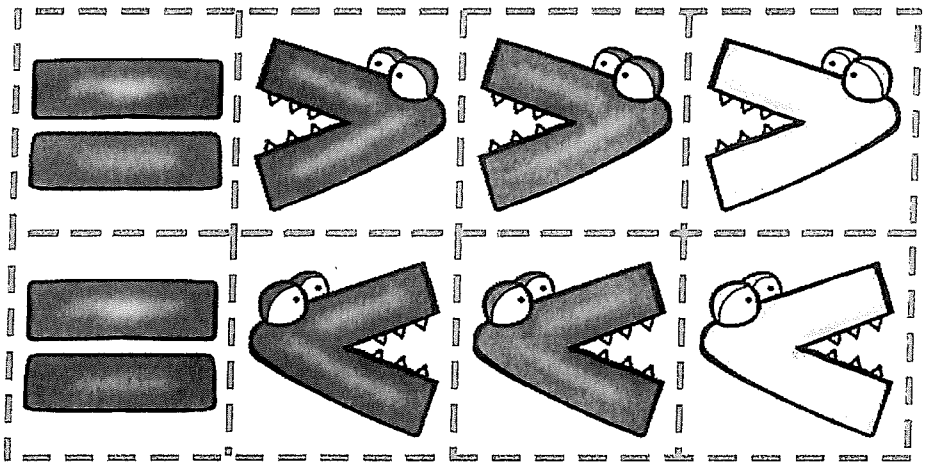