Homework Log

Week of: February 6th - 10th

Day	Homework	Reminders
Monday 2/6	Valentine Shapes	
Tuesday 2/7	Valentine Ten Frames	
Wednesday 2/8	Number 19 (practice, make it, find it, solve it, build it)	
Thursday 2/9	Greater than (>) OR less than (<)	
Friday 2/10		

SCHOLASTIC

My BIG World with CLIFFORD

My name _____

recognizing shapes

Valentine Shapes

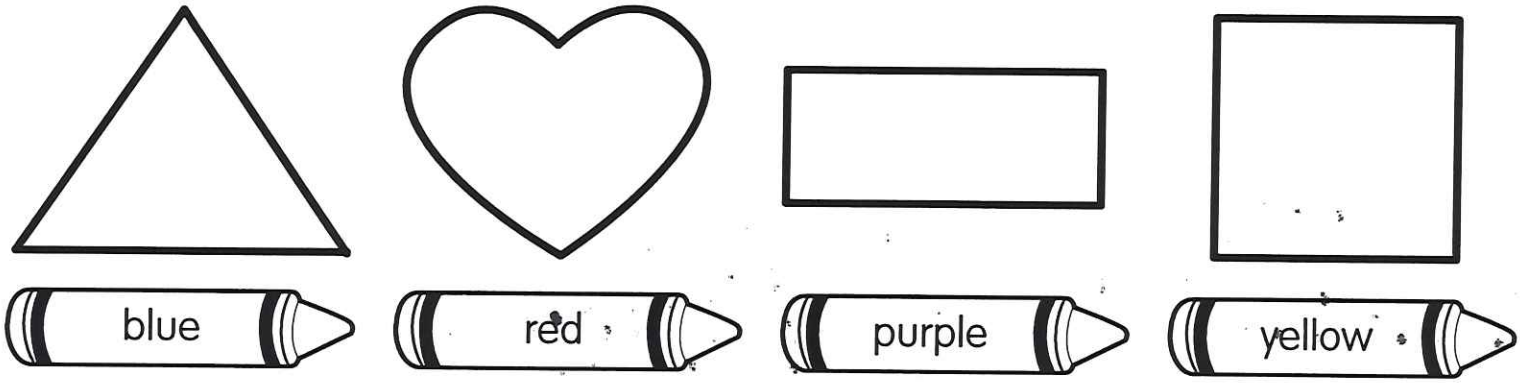

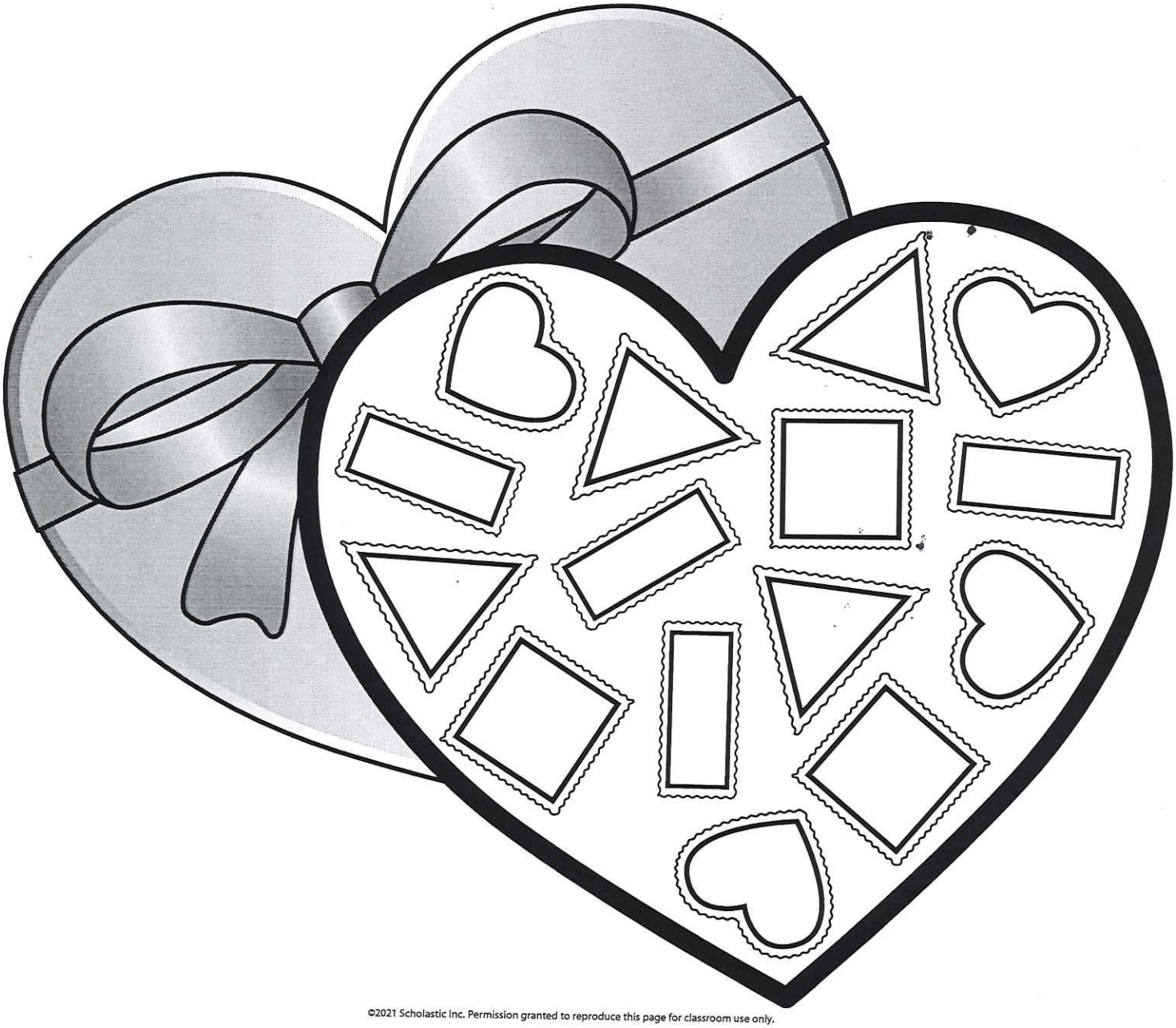

Use the key to color the valentine candies below.

©2021 Scholastic Inc. Permission granted to reproduce this page for classroom use only.

Valentine Ten Frames

Name _____

Fill in the ten frames to match the numbers on the hearts.

3

9

1

5

10

6

7

4

8

2

©The Kindergarten Connection for The Stem Laboratory

Name: _____

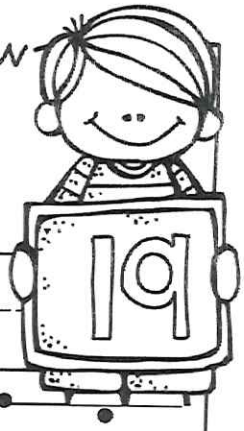

Let's practice the number 19!

Make it:

Find it:

11 19 18 13 19 19 3 12 9 19

Solve it:

10 + ___ = 19

Build it:

©Miss Kindergarten

Name: _____

COMMON CORE | K.CC.7

Greater Than (>) or Less Than (<)

1

3 (>) 1

2

0 ( ) 4

3

6 ( ) 8

4

9 ( ) 3

5

5 ( ) 2

6

8 ( ) 7

Write a greater than or less than sign to solve the equation.