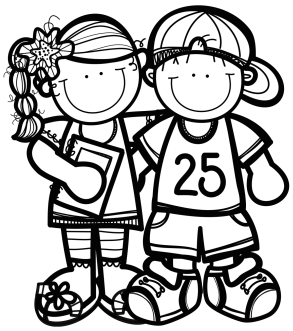

American Math News

January 08 – January 12

Name_____**Sec**_____**Date**_____

Announcements & Reminders

- Dear Family, My class started chapter 18 this week. In this chapter will learn 3D shapes .
- Homework is due Thursday,
- January 11th in green folder.

HAVE A GREAT WEEK!

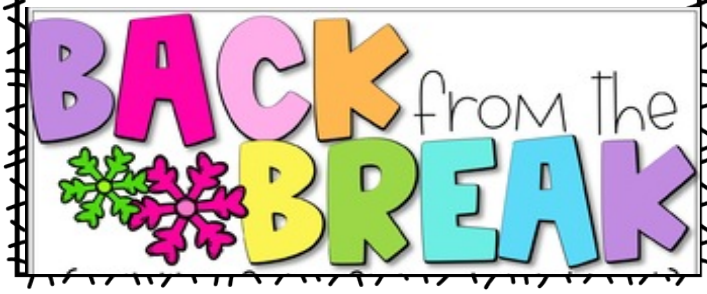

This Week's Homework

Monday	Chapter 18: Pg.1, Pg:2 and Pg:3
Tuesday	Pg.4, Pg:5 and Pg:6
Wednesday	Pg.7, Pg:8 and Pg:9
Thursday	Home work Due
Friday	Chapter 18 Review

American Math Vocabulary`

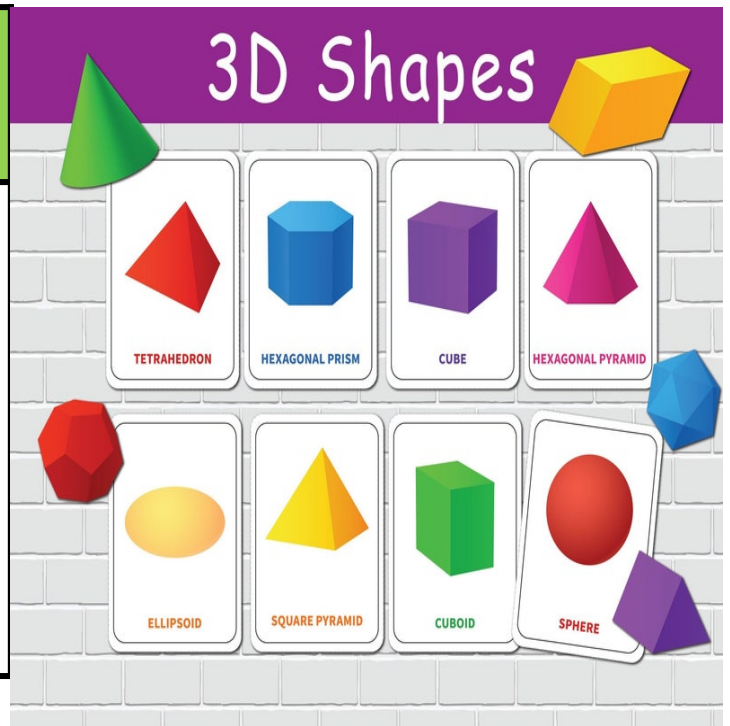

Three-Dimensional Shape, Sphere, Curved Surface, Cube, Flat Surface, Edge, Cylinder, Solid, Above, Below, Beside Next to, In Front of, Behind

Name _____

Identify, Name, and Describe Spheres

1

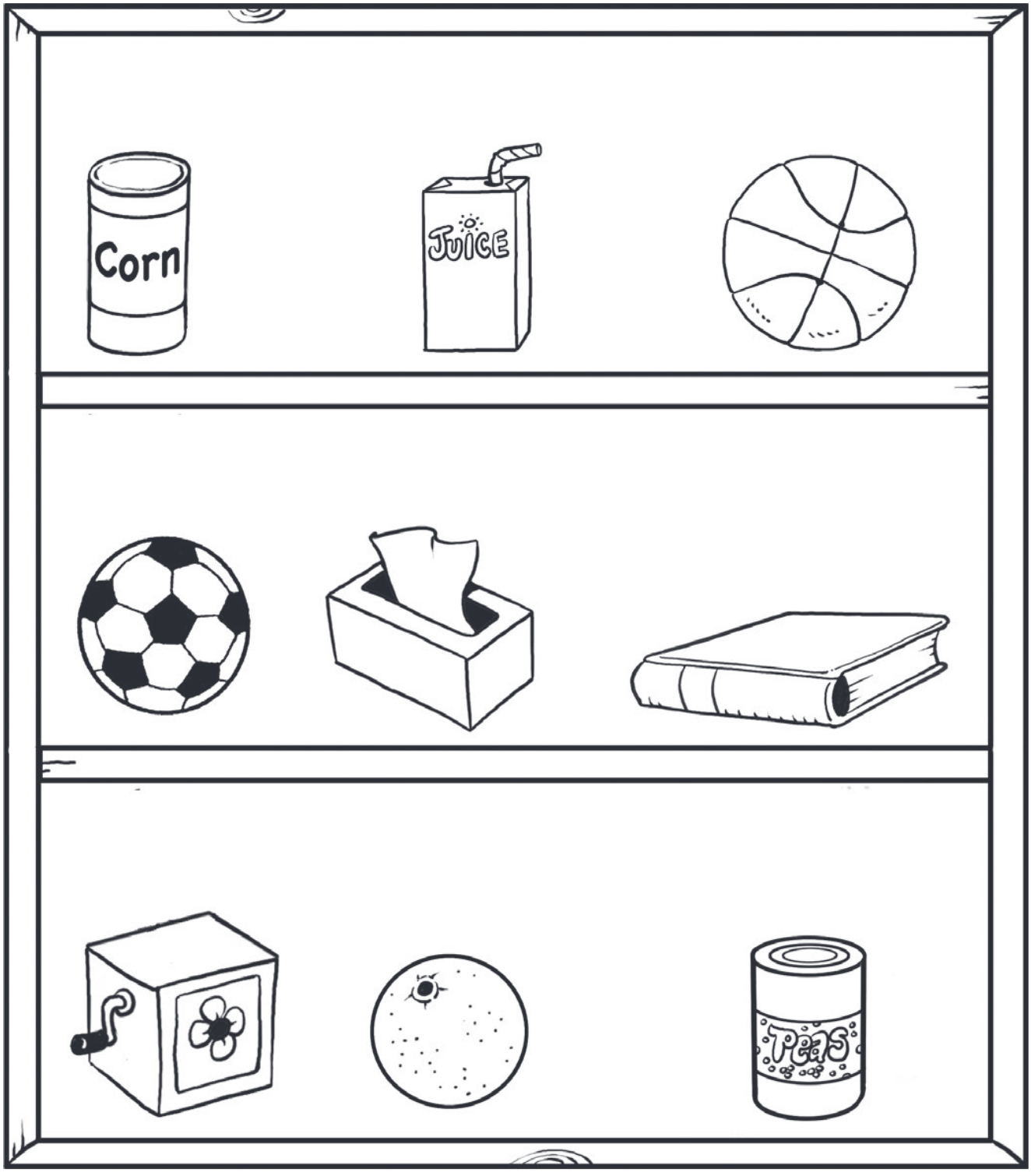

DIRECTIONS 1. Identify the objects that are shaped like a sphere. Mark an X on those objects.

Name _____

Addition at the Beach

1

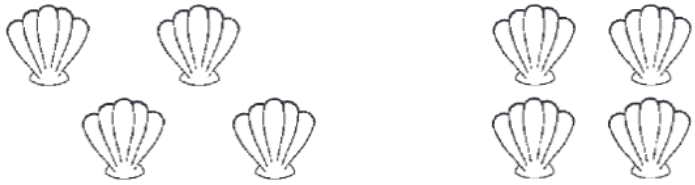

_____ + _____ = _____

2

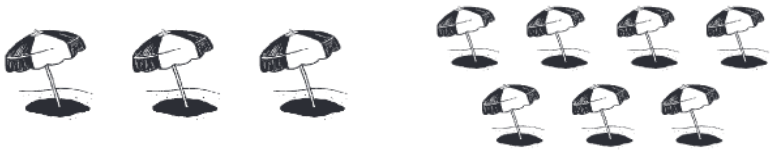

_____ + _____ = _____

3

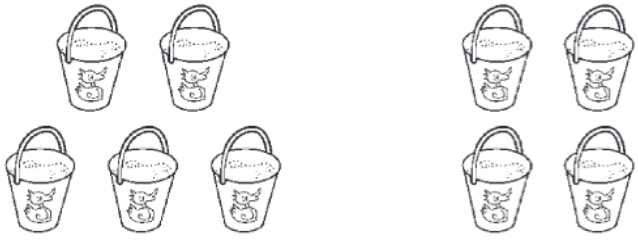

_____ + _____ = _____

1–3 Count and tell how many are in each set. Write the numbers and trace the symbols. Tell a friend how many there are in all.

Name _____

Identify, Name, and Describe Cubes

1

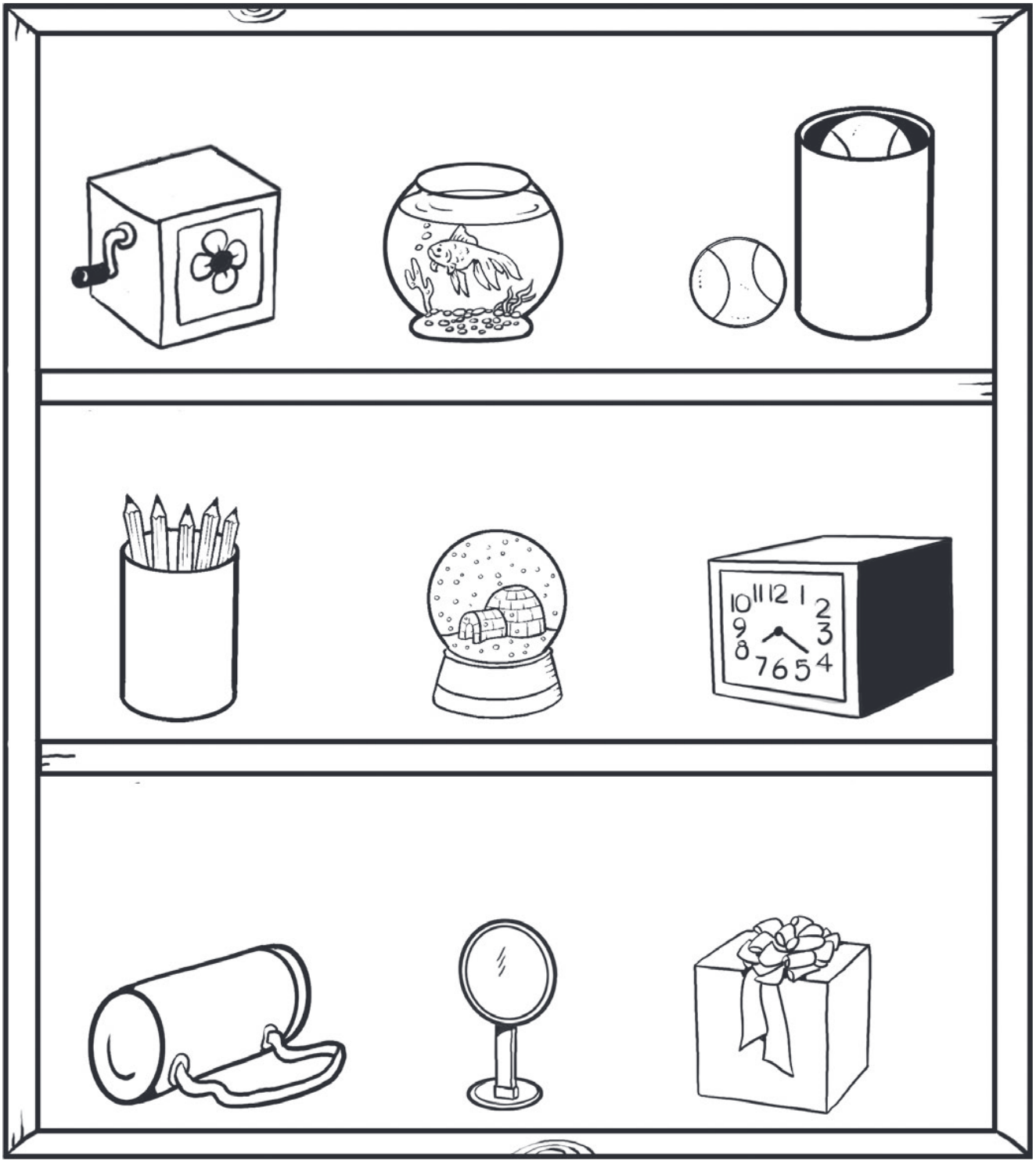

DIRECTIONS 1. Identify the objects that are shaped like a cube. Mark an X on those objects.

Name _____

Identify, Name, and Describe Cylinders

1

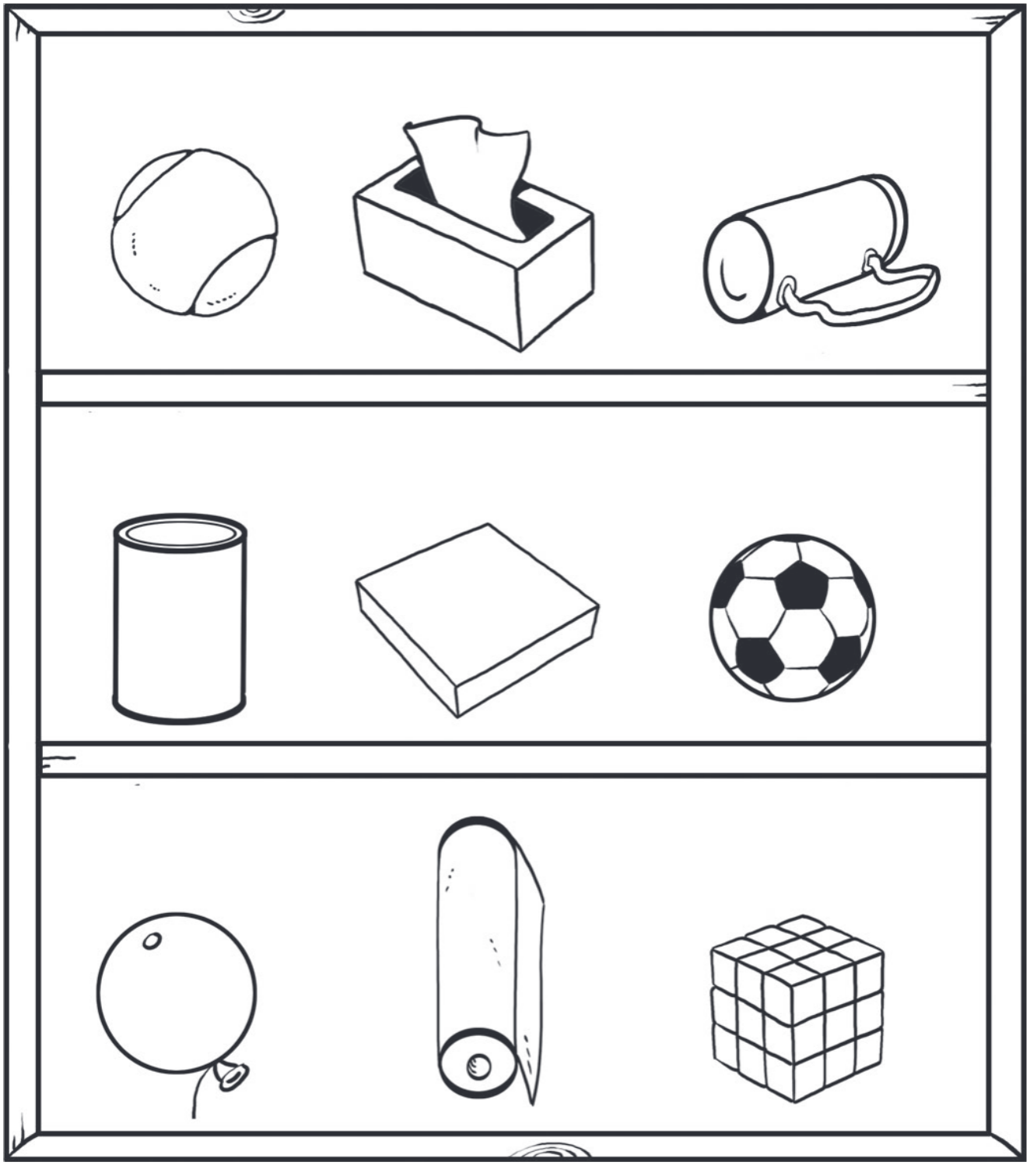

DIRECTIONS 1. Identify the objects that are shaped like a cylinder. Mark an X on those objects.

Name _____

Identify, Name, and Describe Cones

1

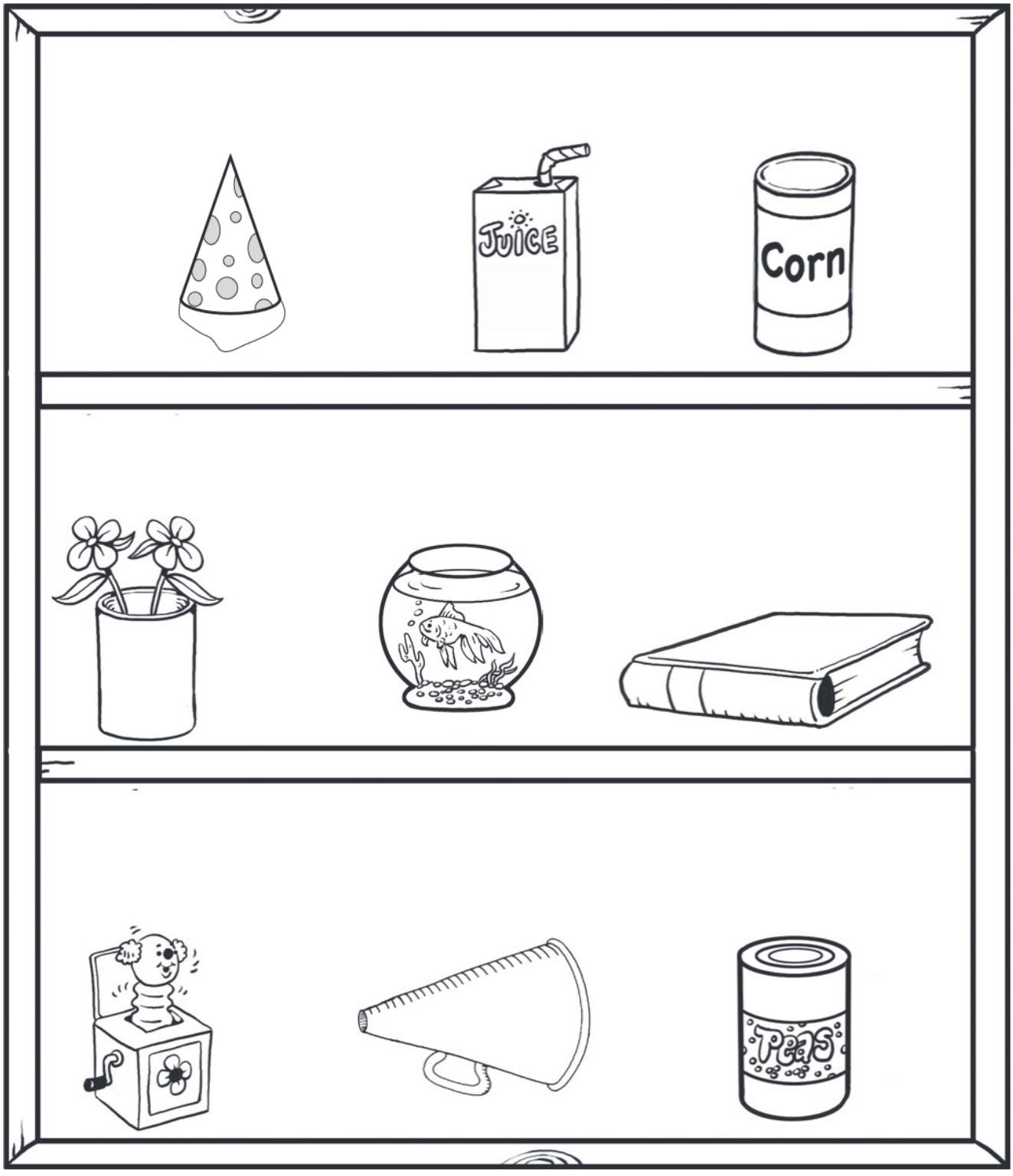

DIRECTIONS 1. Identify the objects that are shaped like a cone. Mark an X on those objects.

Name _____

Compare Three-Dimensional Objects

1		
2		
3		
4		
5		

DIRECTIONS 1–5. Look at the object in the chart. Mark an X under the circle if the flat surface of the object is a circle. Mark an X under the square if the flat surface of the object is a square.

Name _____

Above and Below

1

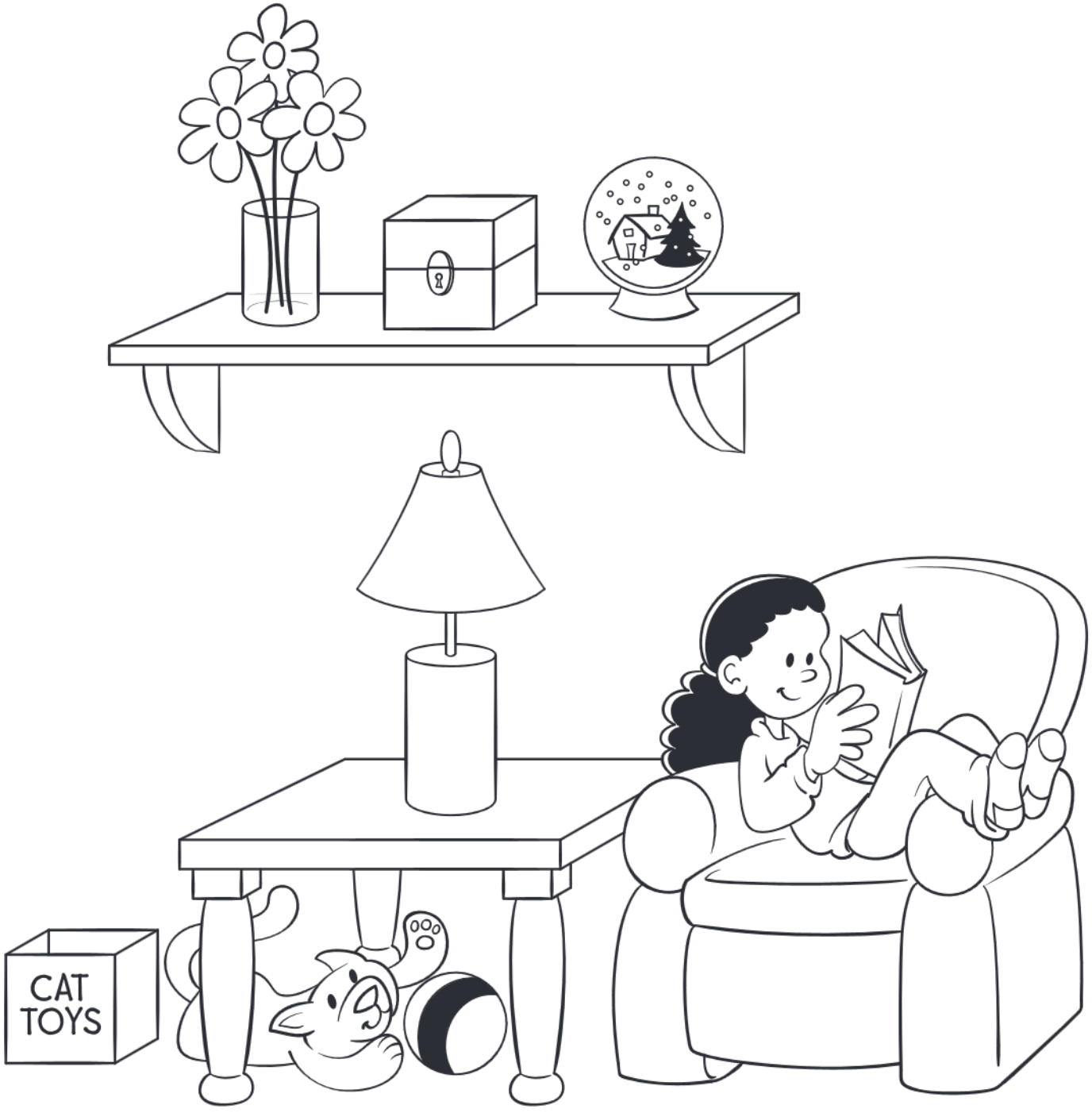

DIRECTIONS 1. Mark an X on the object that is shaped like a sphere below the table. Circle the object that is shaped like a cube above the table.

Name _____

Beside and Next To

1

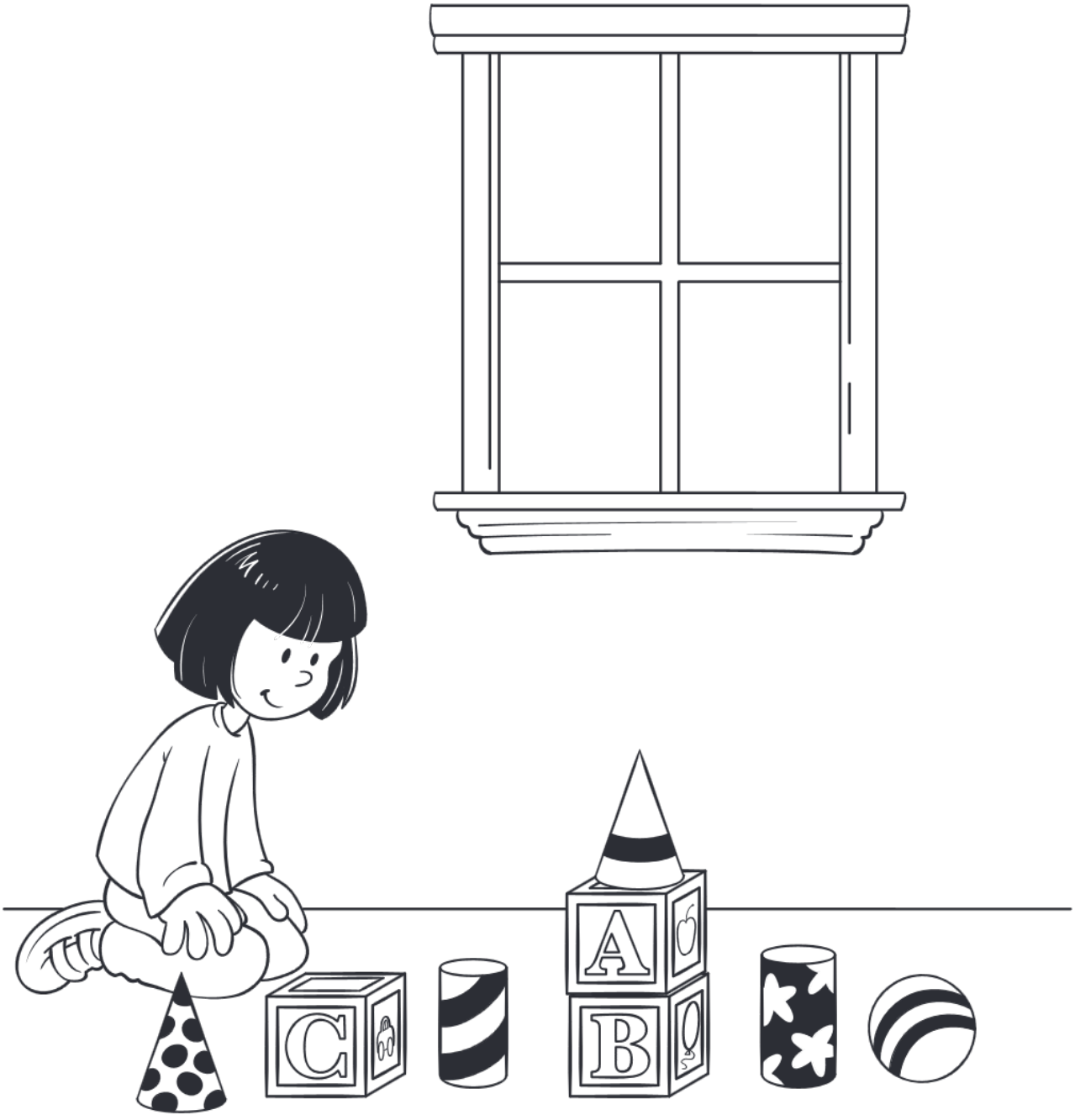

DIRECTIONS 1. Mark an X on the object shaped like a cylinder that is next to the object shaped like a sphere. Circle the object shaped like a cone that is beside the object shaped like a cube. Use the words next to and beside to name the position of other shapes.

Name _____

In Front Of and Behind

1

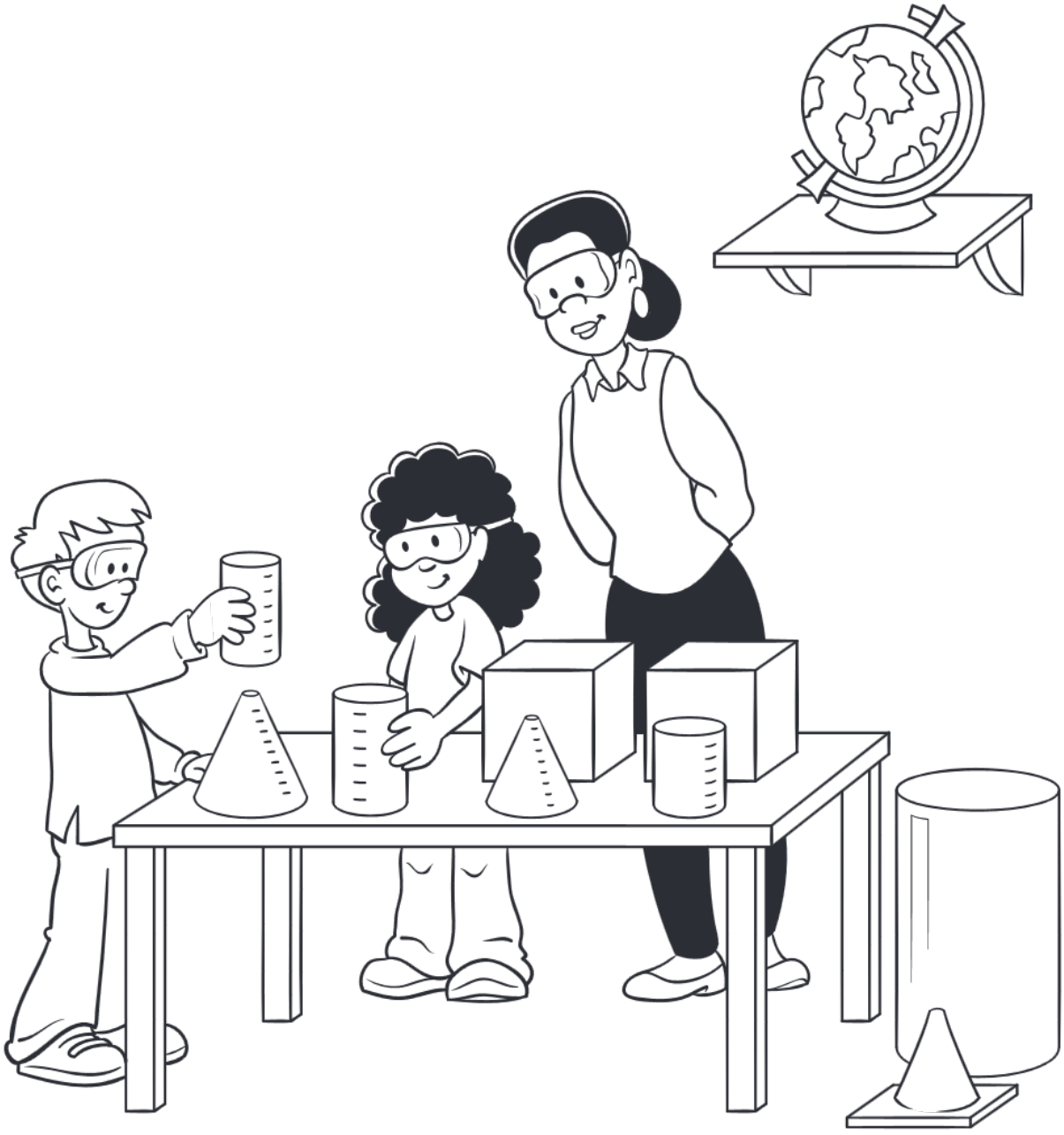

DIRECTIONS 1. Mark an X on the object shaped like a cylinder that is behind the object shaped like a cone. Draw a circle around the object shaped like a cylinder that is in front of the object shaped like a cube. Use the words in front of and behind to name the position of other shapes.